أسئلة كتاب التمارين

الكسر كجزء من مجموعة

أَكْتُبُ الْكَسْرَ الدّالَّ عَلى الشَّيْءِ الْمُلَوَّنِ، ثُمَّ أَقْرَأُهُ:

1 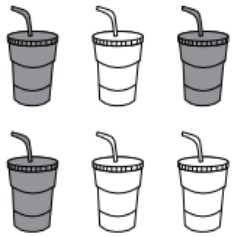 $\frac{3}{6}$

2 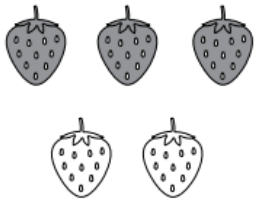 $\frac{3}{5}$

3 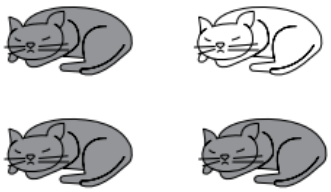 $\frac{3}{4}$

4 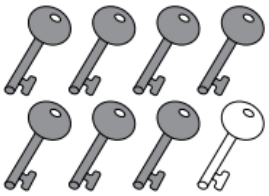 $\frac{7}{8}$

أُلَوِّنُ لِأُمَثِّلَ الْكَسْرَ الْمُعْطى:

5 $\frac{5}{6}$ 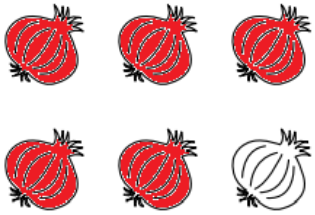

6 $\frac{3}{4}$ 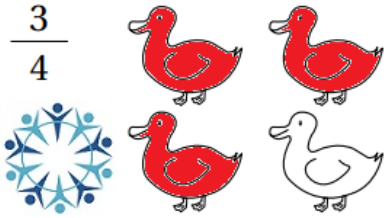

7 $\frac{2}{3}$ 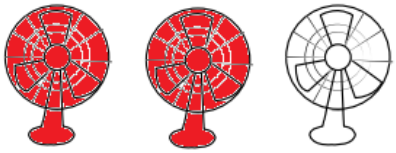

8 $\frac{5}{7}$ 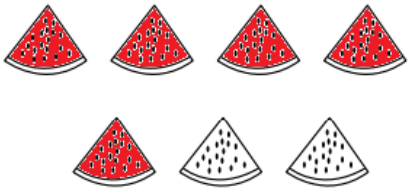

9 $\frac{3}{8}$ 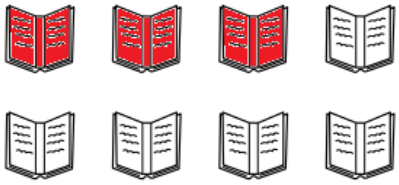

10 $\frac{2}{5}$ 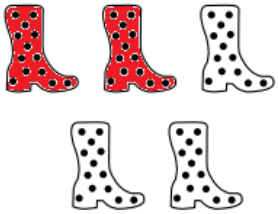